Seesaw

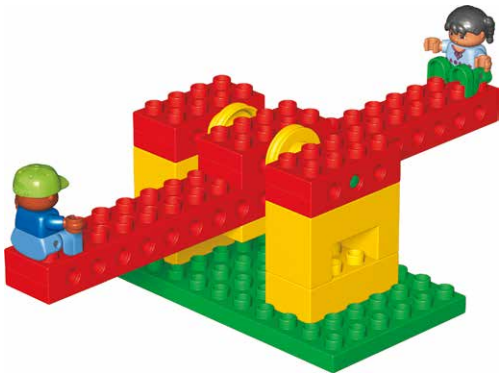

Name(s): _____

_____

Balance or unbalanced?

	My Prediction	What I Discovered
A 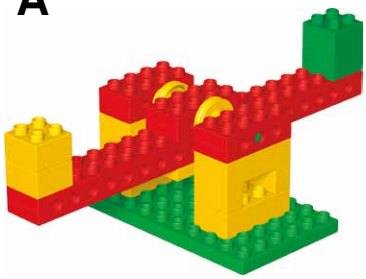		
B 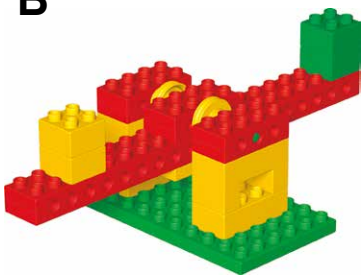		

Unbalanced

Balance

LEGO and the LEGO logo are trademarks of the/sont des marques de commerce du/son marcas registradas de LEGO Group.
©2016 The LEGO Group. All rights reserved.

One brick balance?

C

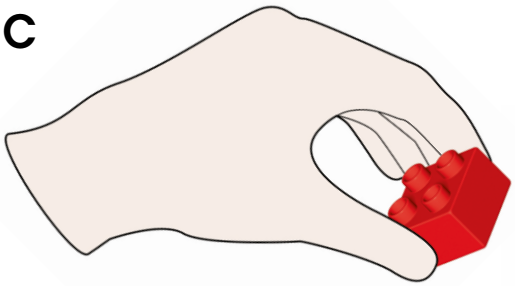

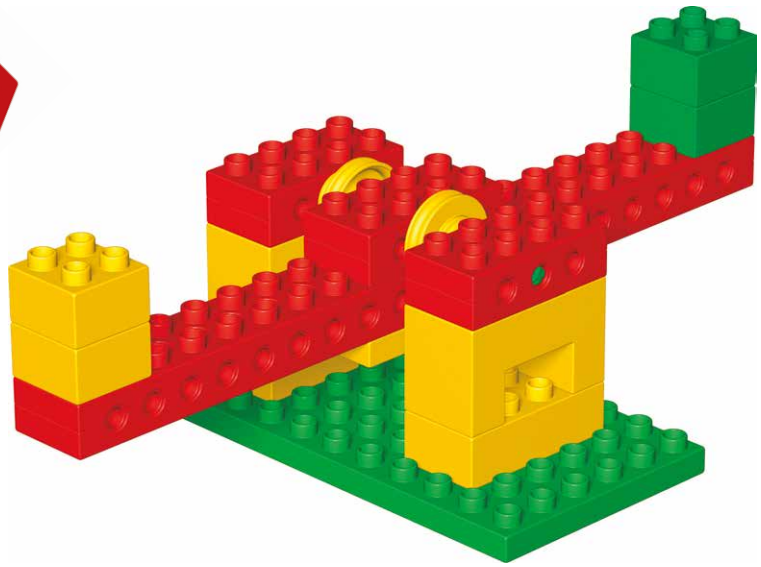

D

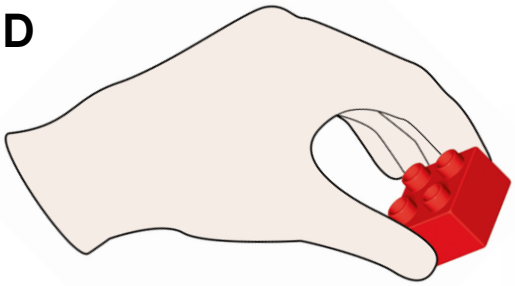

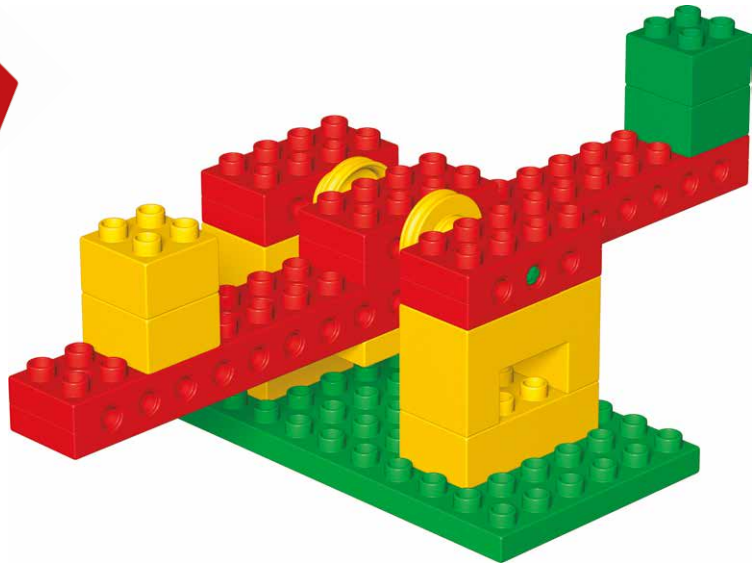

LEGO and the LEGO logo are trademarks of the/sont des marques de commerce du/son marcas registradas de LEGO Group.
©2016 The LEGO Group. All rights reserved.